NCFE Level 1/2 Technical Award in Performance Skills (603/2960/9)

Unit 01 Working in the performance industry

Paper number: P001403

Wednesday 16 March 2022 09.00am – 10.30am

Time allowed: 1 hour 30 minutes

To be completed by the examiner			
Question	Mark	Question	Mark
1		14	
2		15	
3		16 (a)	
4		16 (b)	
5		16 (c)	
6		17 (a)	
7		17 (b)	
8		17 (c) (i)	
9		17 (c) (ii)	
10		17 (d)	
11		17 (e)	
12 (a)		17 (f)	
12 (b)		17 (g)	
13 (a)		18	
13 (b)		19	
13 (c)		20	
		TOTAL MARK	

Learner instructions

- Use black or blue ink.
- Answer **all** questions.
- Read each question carefully.
- You **must** write your responses in the spaces provided.
- You may do rough work in this answer book. Cross through any work you do not wish to be marked.
- All of the work you submit **must** be your own.

Learner information

- The marks available for each question are shown in brackets.
- The maximum mark for this paper is 80.
- You may use a calculator.

Please complete the details below clearly and in BLOCK CAPITALS.

Learner name _____

Centre name _____

PAST PAPER

Examiner use only

Learner number | | Centre number | |

Do not turn over until the invigilator tells you to do so.

All the material in this publication is © NCFE.

Section 1

This section has a possible 9 marks.

We recommend that you spend 10 minutes on this section.

Answer **all** questions in the spaces provided.

PAST PAPER

1 Movement, speech and song can be used to communicate with an audience.

Which **one** of the following is most likely to use movement, speech and song?

[1 mark]

A An actor

B A dancer

C A musical theatre performer

D A singer

Answer _____

2 Keeping in time with a strong, regular pattern of movement or sound is a communicative skill.

Which **one** of the following is this skill?

[1 mark]

A Fluency

B Intonation

C Posture

D Rhythm

Answer _____

PAST PAPER

DO NOT WRITE IN THIS SPACE

3 A dancer may use a movement or position of the hand, arm, body or head to express an emotion.

Which **one** of the following is this skill?

[1 mark]

A Characterisation

B Dynamics

C Gesture

D Phrasing

Answer _____

4 Which **one** of the following production roles would be responsible for moving the set during a performance?

[1 mark]

A Front of house

B Prop handler

C Sound technician

D Stage hand

Answer _____

5 Which **one** of the following refers to the maximum occupancy of a performance venue?

[1 mark]

A Access arrangements

B Audience capacity

DO NOT WRITE IN THIS SPACE

PAST PAPER

C Audience demographic

D Suitability of space

Answer

_____

6 Which **one** of the following service providers would be responsible for rigging the lights in a theatre?

[1 mark]

A Crew

B Security

C Staging

D Steward

Answer

_____

7 Creative Scotland is which **one** of the following?

[1 mark]

A A charitable trust

B A funding organisation

C A marketing brand

D An awarding committee

Answer

_____

PAST PAPER

DO NOT WRITE IN THIS SPACE

Examiner use only

8 Which **one** of the following interviews performers for articles to be published in the media?

[1 mark]

A A journalist

B A manager

C An agent

D A producer

Answer _____

PAST PAPER

9 The audience are often given a biography of each performer in the cast of a production.

Which **one** of the following includes these biographies?

[1 mark]

A CV

B Flyer

C Poster

D Programme

Answer _____

Please turn over for Section 2.

PAST PAPER

DO NOT WRITE IN THIS SPACE

Examiner use only

Examiner use only

Section 2

This section has a possible 50 marks.

We recommend that you spend 50 minutes on this section.

Answer **all** questions in the spaces provided.

PAST PAPER

10

Identify **two different** sources of information about employment opportunities in the performance industry **and** explain how a performer could use **each** of these sources to find work.

[4 marks]

Source 1:

Use:

Source 2:

Use:

11

Identify the following pre-production roles:

Role 1: a person who tells the actors where to move and how to speak.
Role 2: a person who writes the music.

[2 marks]

Role 1

Role 2:

DO NOT WRITE IN THIS SPACE

PAST PAPER

Examiner use only

PAST PAPER

12 (a) Amelia works as a freelance performer and is updating her financial records and accounts.

Examiner use only

Explain **one** reason why keeping financial records and accounts is important.

[2 marks]

12 (b) Identify **two** payments or expenses that a performer might need to send an invoice for **and** describe the process of invoicing.

[4 marks]

Payment 1:

Payment 2:

Invoicing:

DO NOT WRITE IN THIS SPACE

PAST PAPER

Please turn over for the next question.

Examiner use only

PAST PAPER

13 (a) A musician is looking for performance work and has created a demo.

Identify **two** typical audiences for a demo.

[2 marks]

1:

2:

13 (b) Evaluative understanding is a creative quality a performer could use to be successful.

Identify **and** describe **two other** creative qualities a performer could use to be successful.

[4 marks]

Quality 1:

Description:

Quality 2:

Description:

PAST PAPER

DO NOT WRITE IN THIS SPACE

13 **(c)** Give **one** example of how a musician demonstrates dynamics in a piece of music.

[1 mark]

14 Explain **two** reasons why dancers should know the terminology used in the rehearsal process.

[4 marks]

Reason 1:

Reason 2:

DO NOT WRITE IN THIS SPACE

PAST PAPER

Please turn over for the next question.

15 Isaac is a musician and a member of the Musicians' Union. A venue has not paid him, so he is going to ask the Union for help.

Explain **one** way the Musicians' Union can help Isaac.

[2 marks]

16 **(a)** A group of performers are working as part of an ensemble to devise a show.

Explain **two** advantages of working with others to devise a show.

[4 marks]

Advantage 1:

PAST PAPER

DO NOT WRITE IN THIS SPACE

Examiner use only

Advantage 2:

16 (b) Explain **one** way a charitable foundation could provide help with a performance.

[2 marks]

16 (c) A performance needs appropriate insurance before performing at a professional venue.

Give **one** example of what the insurance could cover.

[1 mark]

PAST PAPER

Examiner use only

Please turn over for the next question.

DO NOT WRITE IN THIS SPACE

PAST PAPER

17 (a) Emily is promoting a performance in a city-centre arena that will need to close at 10.30 pm.

Identify the regulation that requires a venue to close at a specified time **and** explain **one** reason why this regulation might be needed.

[3 marks]

Regulation:

_____

Reason:

_____

Examiner use only

17 (b) Emily needs to make sure health and safety requirements are in place before this performance goes ahead.

Identify **two** health and safety requirements that need to be in place.

[2 marks]

1:

2:

PAST PAPER

DO NOT WRITE IN THIS SPACE

17 (c)(i) Emily is calculating the outgoings for the performance.

Table 1 shows service provider costs.

Table 1

	Catering	**Security**	**Stewarding**
Service provider costs (£)	250	550	200

Analyse the data in **Table 1** to calculate the total cost of service providers for the performance.

[1 mark]

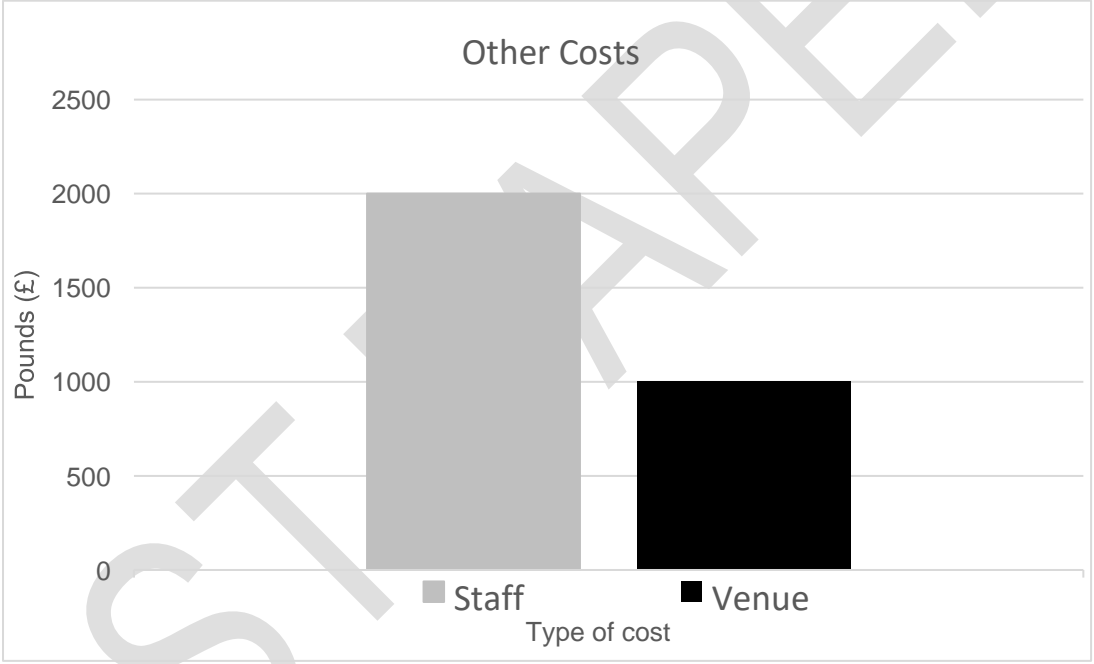

Figure 1

17 (c)(ii) Figure 1 shows the other costs for the performance.

Analyse the information in **Figure 1** to calculate the other costs of the performance.

[1 mark]

17 (d) Producers are planning the timeline for the rehearsals and performance.

Identify **three** stages of preparation the producers might include in this timeline, **other than** rehearsals and performance.

[3 marks]

DO NOT WRITE IN THIS SPACE

Examiner use only

PAST PAPER

Examiner use only

1:

2:

3:

17 (e) Emily is hiring a catering company to provide food for performers and crew during the event.

Explain **one** factor the company should consider when they cater for the performers and crew.

[2 marks]

17 (f) The production team is considering which types of merchandise should be sold at the performance.

PAST PAPER

DO NOT WRITE IN THIS SPACE

Identify **two** types of merchandise that could be sold **and** briefly explain how **each** type might add to the success of the performance.

[4 marks]

Merchandise 1:

Explanation:

Merchandise 2:

Explanation:

17 (g) Emily needs to make sure the production team attends rehearsals.

Identify **two** production roles that need to be at the technical rehearsal.

[2 marks]

1:

2:

Please turn over for Section 3.

PAST PAPER

DO NOT WRITE IN THIS SPACE

Examiner use only

Examiner use only

PAST PAPER

Examiner use only

Section 3

This section has a possible 21 marks.

We recommend that you spend 30 minutes on this section.

Answer **all** questions in the spaces provided.

PAST PAPER

Examiner use only

DO NOT WRITE IN THIS SPACE

18 Charlie works part-time in a front-of-house role in a theatre. Charlie wants to become an actor and has been offered a role in a short play. Charlie would need to attend full-time rehearsals for a month.

Evaluate whether Charlie should accept the role in the play.

[6 marks]

PAST PAPER

16

PAST PAPER

19 George has joined a choir that is rehearsing for a concert.

Evaluate the professional qualities that a singer needs to have for a performance.

[6 marks]

DO NOT WRITE IN THIS SPACE

PAST PAPER

20 Jaz is producing a pantomime and is searching for a suitable venue. Tickets will be sold to large school groups, including those whose students have a range of special educational needs and disabilities.

Analyse the factors Jaz will need to consider when choosing a venue for the pantomime.

[9 marks]

PAST PAPER

Examiner use only

DO NOT WRITE IN THIS SPACE

PAST PAPER

Examiner use only

DO NOT WRITE IN THIS SPACE

This is the end of the external assessment.

PAST PAPER

This page is intentionally left blank.

PAST PAPER

PAST PAPER